© www.baby-flash.com

Raggruppa e completa

Raggruppa per 5

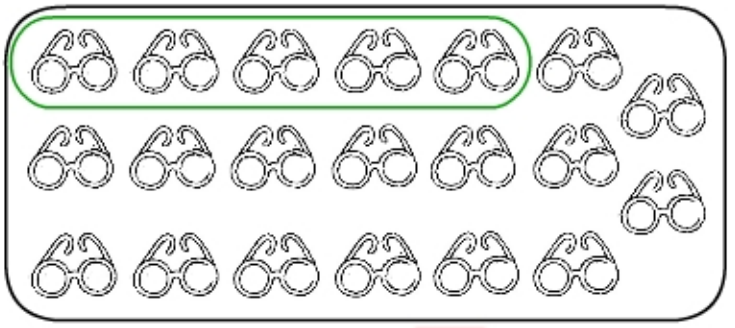

Il 5 sta nel 20 ☐ volte

20 : 5 = ☐

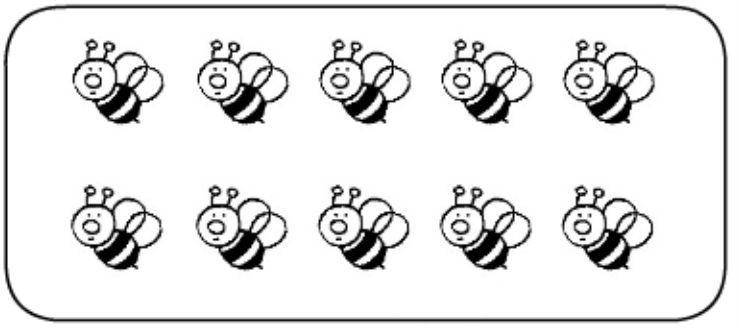

Il 5 sta nell' 10 ☐ volte

10 : 5 = ☐

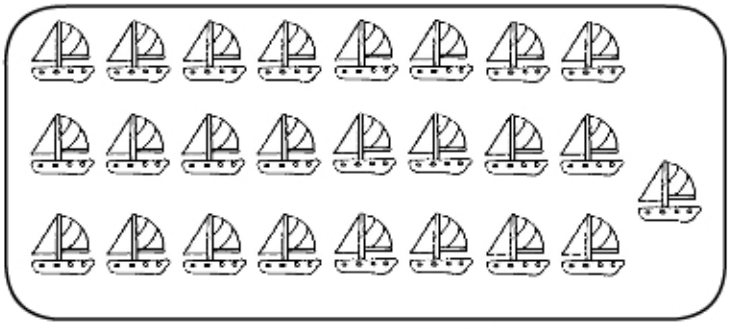

Il 5 sta nel 25 ☐ volte

25 : 5 = ☐

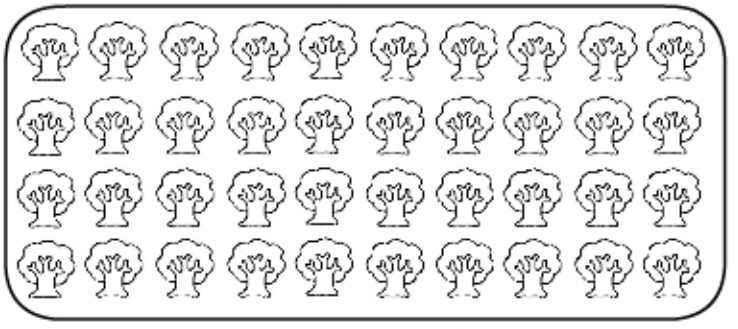

Il 5 sta nell' 40 ☐ volte

40 : 5 = ☐

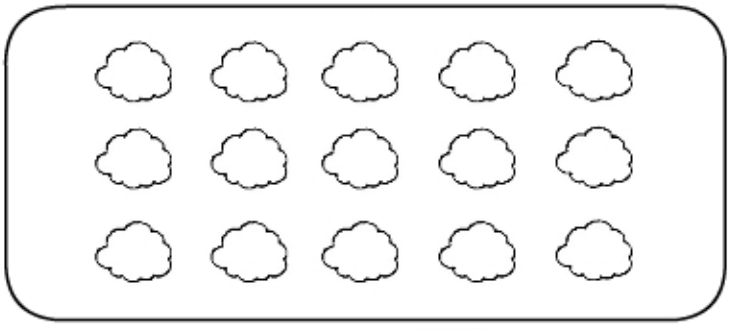

Il 5 sta nel 15 ☐ volte

15 : 5 = ☐

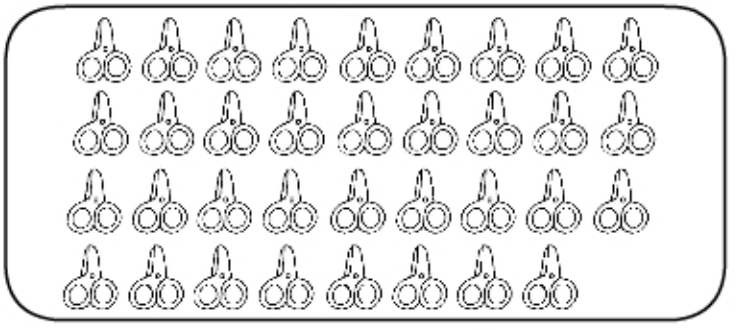

Il 5 sta nell' 35 ☐ volte

35 : 5 = ☐

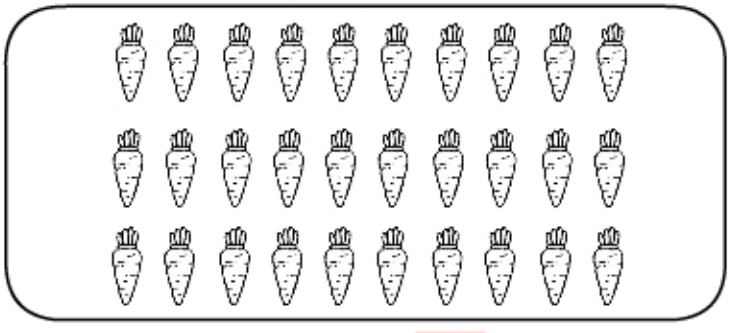

Il 5 sta nel 30 ☐ volte

30 : 5 = ☐

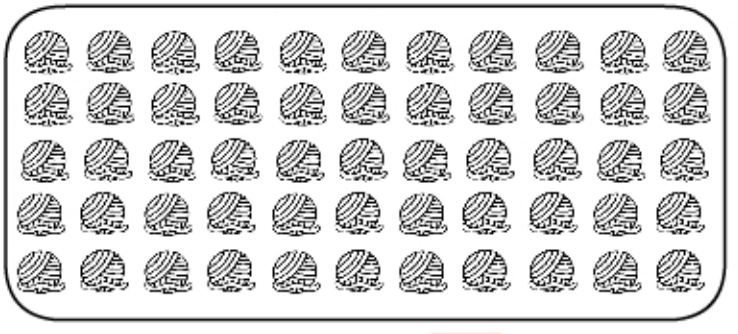

Il 5 sta nell' 55 ☐ volte

55 : 5 = ☐