© www.baby-flash.com

Raggruppa e completa

Raggruppa per 3

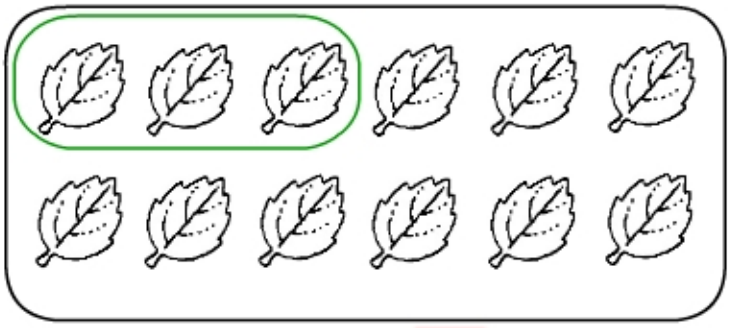

Il 3 sta nel 12 ☐ volte

12 : 3 = ☐

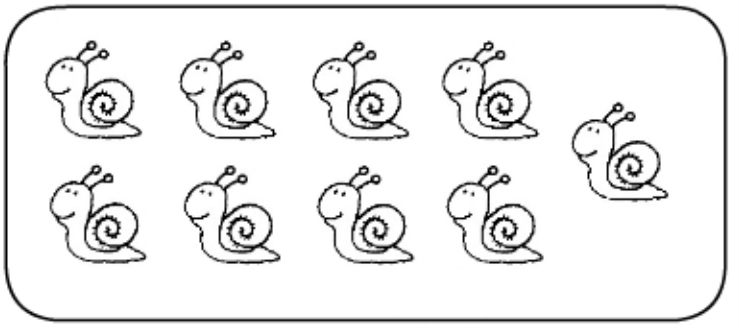

Il 3 sta nell' 9 ☐ volte

9 : 3 = ☐

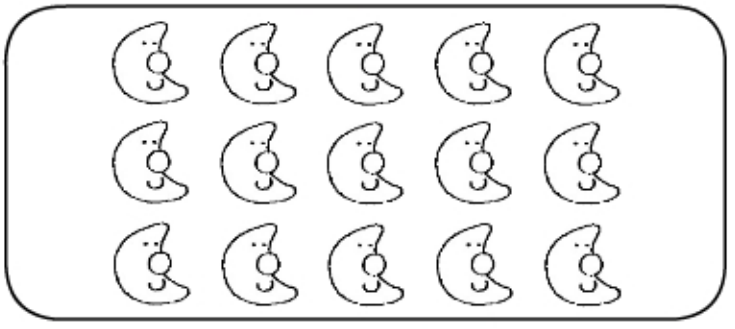

Il 3 sta nel 15 ☐ volte

15 : 3 = ☐

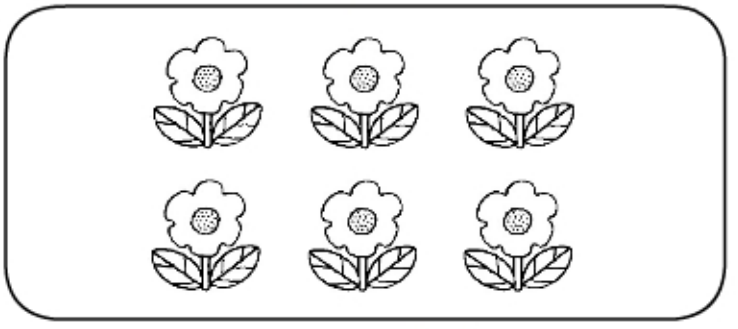

Il 3 sta nell' 6 ☐ volte

6 : 3 = ☐

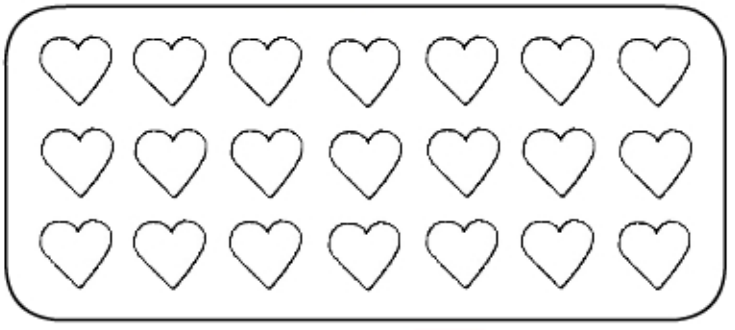

Il 3 sta nel 21 ☐ volte

21 : 3 = ☐

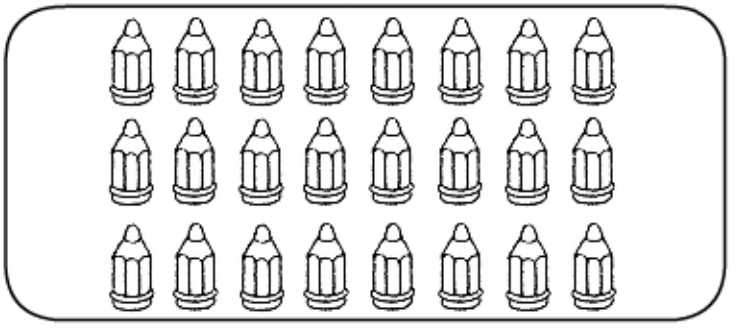

Il 3 sta nell' 24 ☐ volte

24 : 3 = ☐

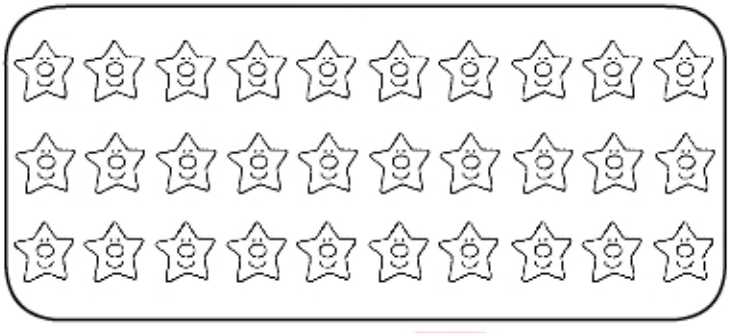

Il 3 sta nel 30 ☐ volte

30 : 3 = ☐

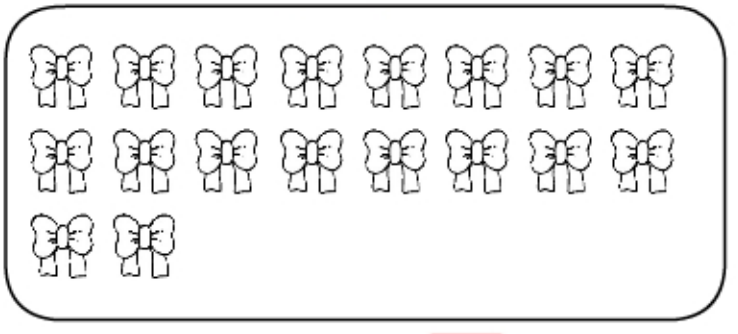

Il 3 sta nell' 18 ☐ volte

18 : 3 = ☐