© www.baby-flash.com

Il numero 5

COMPLETA LA SCHEDA

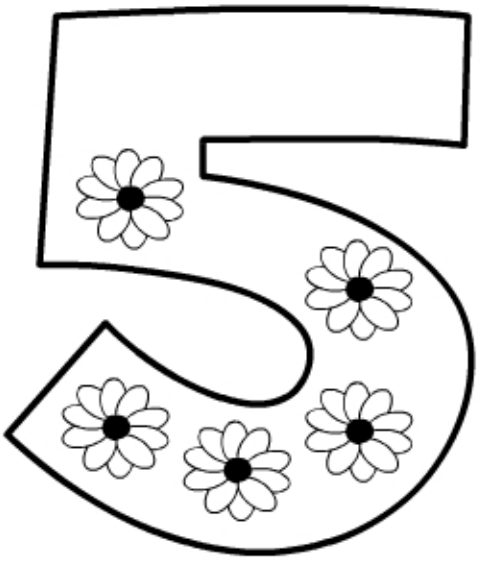

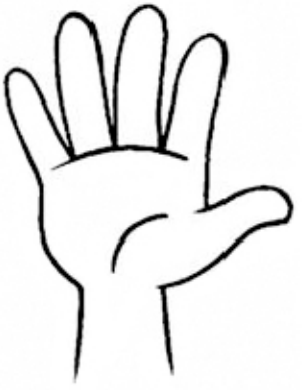

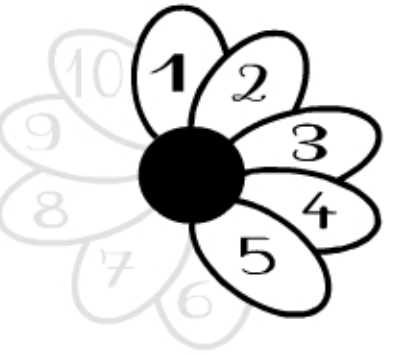

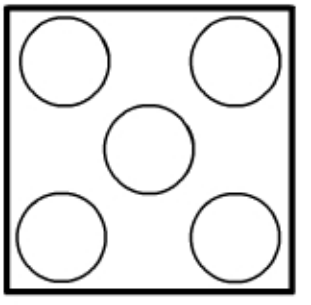

5	5	5	5	5

cinque	cinque
cinque	cinque
CINQUE	CINQUE