© www.baby-flash.com

Le decine e le unità 2

Raggruppa per 10 e scrivi il numero nella tabella

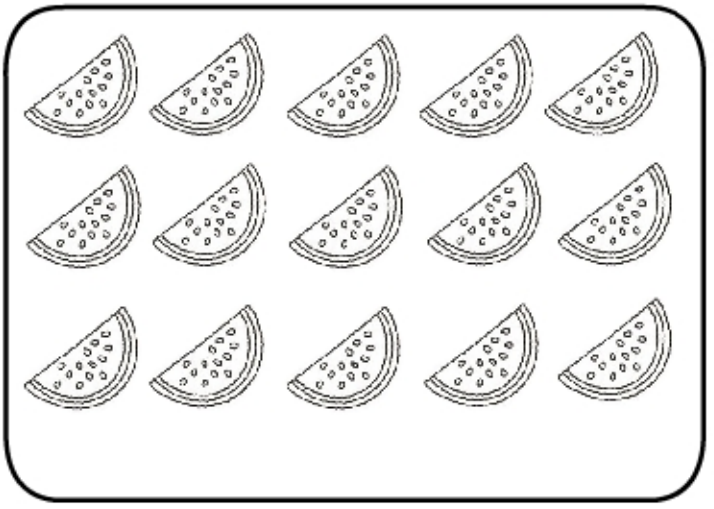

da	u
.....	.....

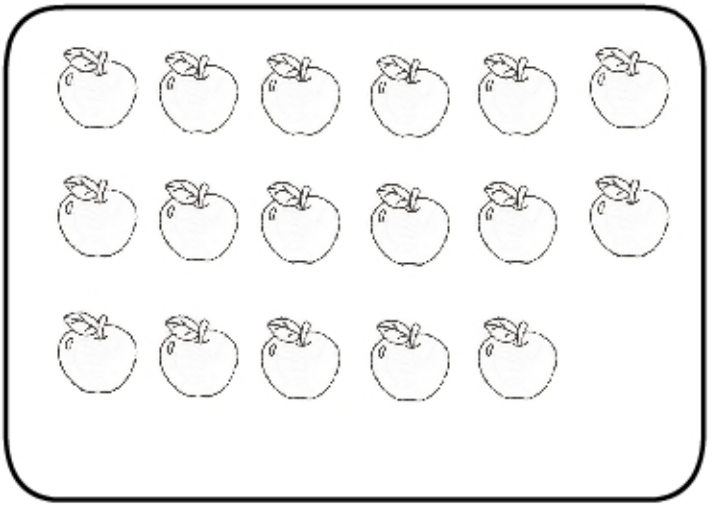

da	u
.....	.....

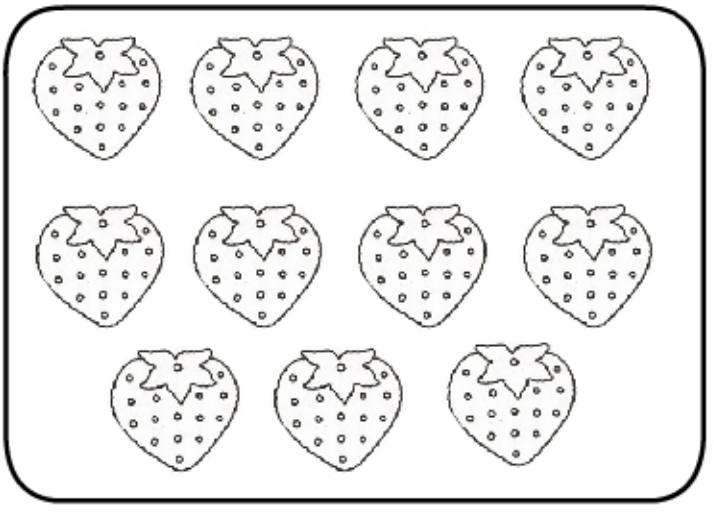

da	u
.....	.....

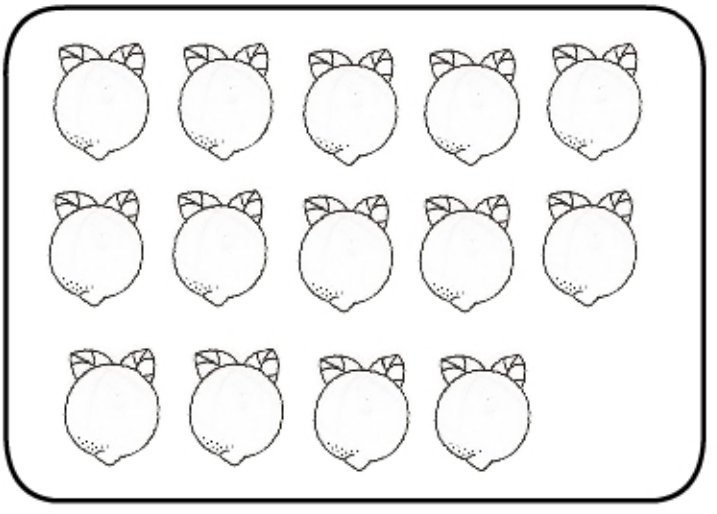

da	u
.....	.....

SCRIVI I NUMERI IN LETTERE

.....	.....
.....	.....